Addition to 20 Worksheet

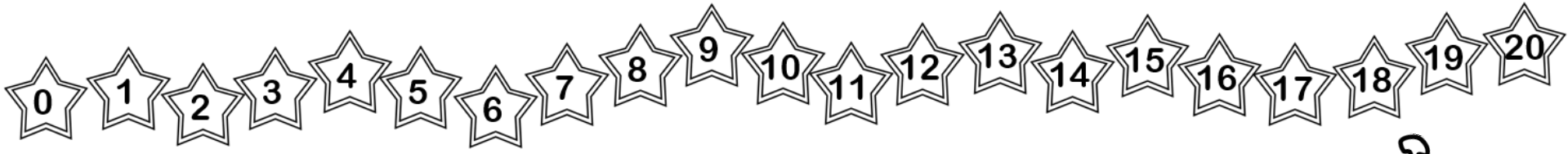

Using the number line to help answer the addition sums below.

3 + 5 =

10 + 9 =

2 + 7 =

11 + 3 =

6 + 5 =

1 + 17 =

9 + 6 =

13 + 7 =

12 + 4 =

8 + 4 =

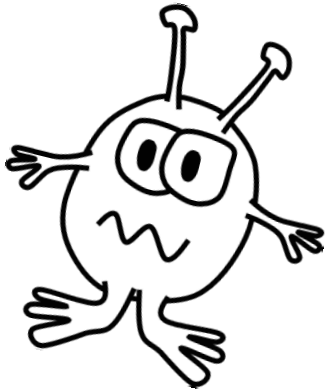

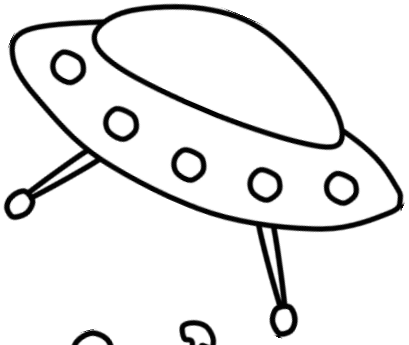

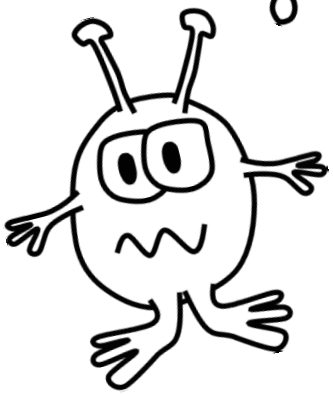

Addition to 20 Worksheet 2

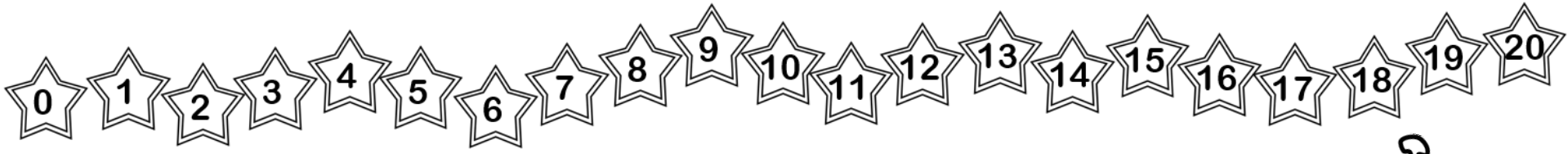

Using the number line to help answer the addition sums below.

5 + 3 =

9 + 9 =

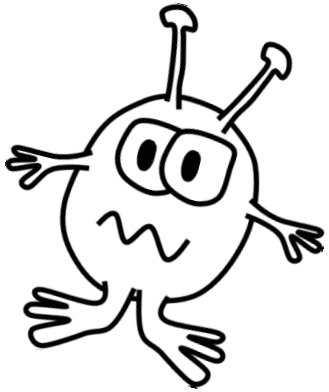

9 + 1 =

5 + 13 =

6 + 7 =

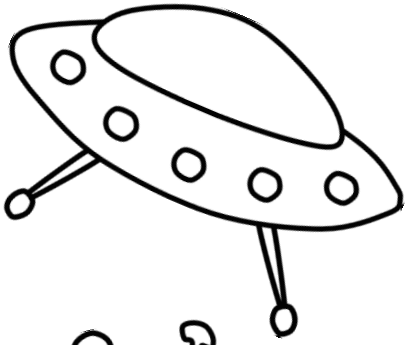

16 + 4 =

9 + 6 =

2 + 11 =

14 + 3 =

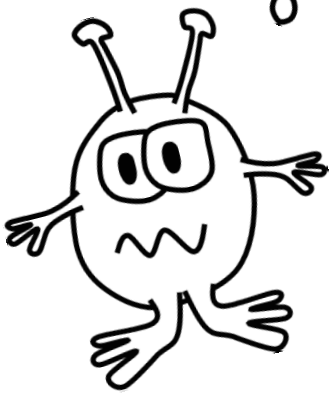

3 + 12 =